Example

Count in multiples of 5

Easier

start number: 5 → add 5 more: 10 → add 5 more: 15

Complete the following sequences

a) 0, 5, ___, 15, ___, ___

b) 10, ___, 20, 25, ___, 35, ___

c) 5, 10, 15, ___, 25, 30, ___, 40

d) 25, ___, 35, 40, ___

e) 15, ___, 25, 30, ___, ___

f) 30, ___, ___, ___, 50

SUCCEEDU Worksheets

Count in multiples of 5

Medium

Example

count 5 less → 10

start number → 15

add 5 more → 20

add 5 more → 25

Complete the following sequences

a) 30 35 ____ 45 ____ ____

b) 45 ____ 55 60 ____ 70 ____

c) 65 70 ____ ____ 85 90 ____ ____

d) 15 ____ ____ 30 ____

e) ____ 25 ____ 35 ____ ____

f) 40 ____ ____ ____ ____

SUCCEEDU Worksheets

Count in multiples of 5

Example

Challenge

count 5 less → 145

start number → 150

add 5 more → 155

add 5 more → 160

Complete the following sequences

a) 100, 105, ____, 115, ____, ____

b) 85, ____, ____, 100, ____, ____, 115

c) ____, 125, ____, ____, 140, ____, ____, ____

d) 80, ____, ____, 95, ____

e) ____, 160, ____, 170, ____, ____

f) 95, ____, ____, ____, ____

SUCCEEDU Worksheets

Count in multiples of 5

Easier

Answers

Complete the following sequences

a) 0 5 10 15 20 25

b) 10 15 20 25 30 35 40

c) 5 10 15 20 25 30 35 40

d) 25 30 35 40 45

e) 15 20 25 30 35 40

f) 30 35 40 45 50

SUCCEEDU Worksheets

Count in multiples of 5

Medium

Answers

Complete the following sequences

a) 30 35 40 45 50 55

b) 45 50 55 60 65 70 75

c) 65 70 75 80 85 90 95 100

d) 15 20 25 30 35

e) 20 25 30 35 40 45

f) 40 45 50 55 60

SUCCEEDU Worksheets

Count in multiples of 5

Challenge

Answers

Complete the following sequences

a) 100 105 110 115 120 125

b) 85 90 95 100 105 110 115

c) 120 125 130 135 140 145 150 155

d) 80 85 90 95 100

e) 155 160 165 170 175 180

f) 95 100 105 110 115

SUCCEEDU Worksheets