Example

Count in multiples of 2

Easier

start number 4 → add 2 more → 6 → add 2 more → 8

Complete the following sequences

a) 2 4 ___ 8 ___ ___

b) 6 ___ 10 12 ___ 16 ___

c) 4 6 8 ___ 12 14 ___ 18

d) 10 ___ 14 16 ___

e) 8 ___ 12 14 ___ ___

f) 0 ___ ___ ___ 8

SUCCEEDU Worksheets

Example

Count in multiples of 2

Medium

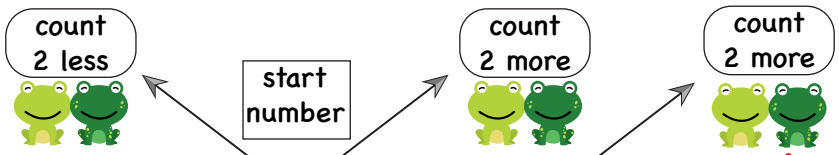

Complete the following sequences

a) 16 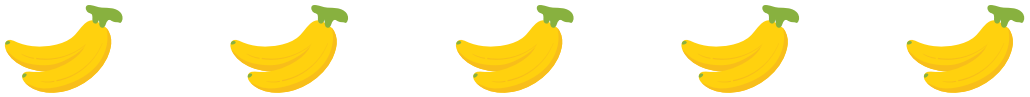 18 ____ 22 ____ ____

b) 20 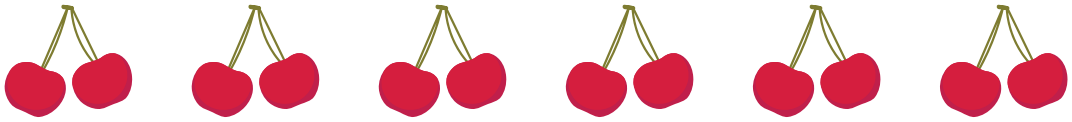 ____ 24 26 ____ 30 ____

c) 14 16 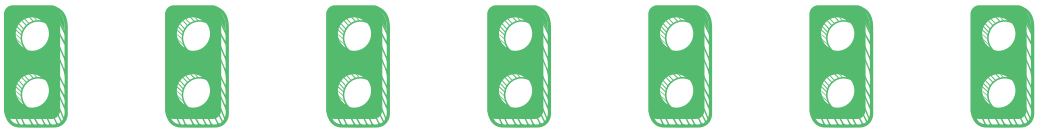 ____ ____ 22 24 ____ ____

d) 24 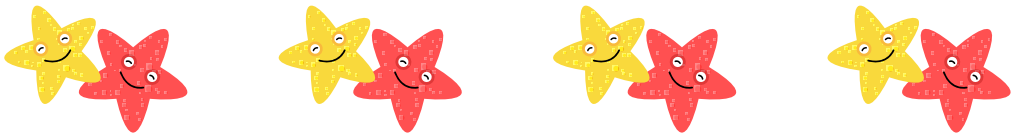 ____ ____ 30 ____

e) 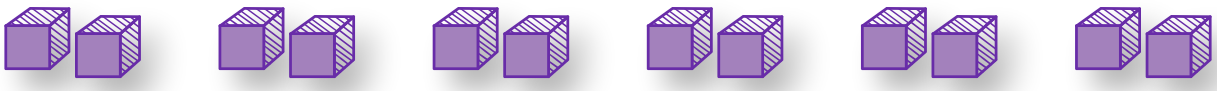 ____ 36 ____ 40 ____ ____

f) 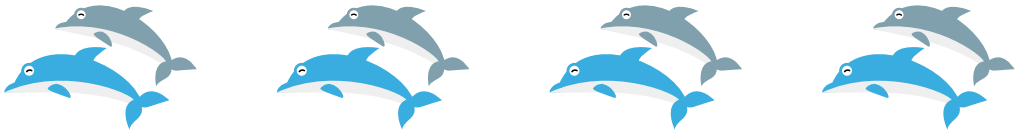 28 ____ ____ ____ 36

SUCCEEDU Worksheets

Example

Count in multiples of 2

Challenge

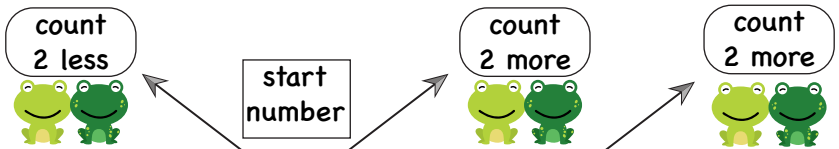

Complete the following sequences

a) 40 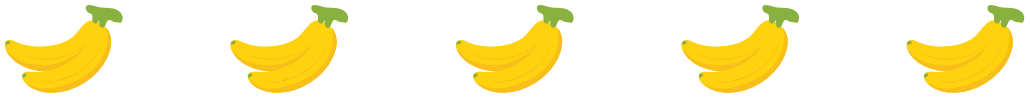 42 ____ 46 ____ ____

b) 32 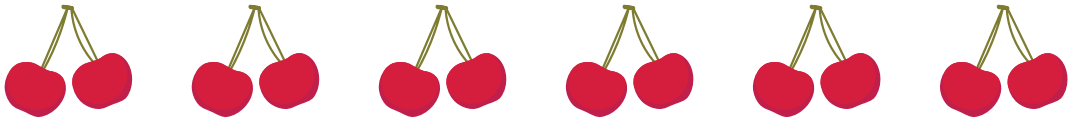 ____ ____ 38 ____ ____ 44

c) 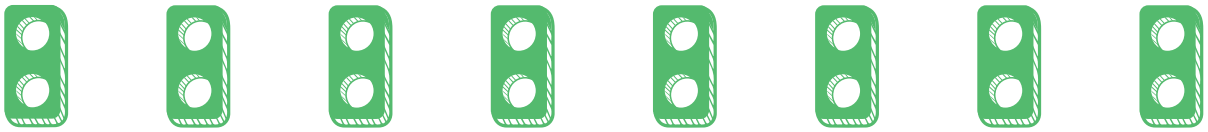 ____ 52 ____ ____ 58 ____ ____ ____

d) 62 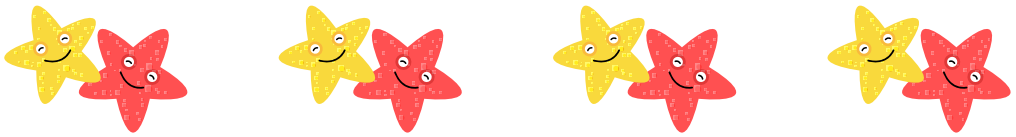 ____ ____ 68 ____

e) 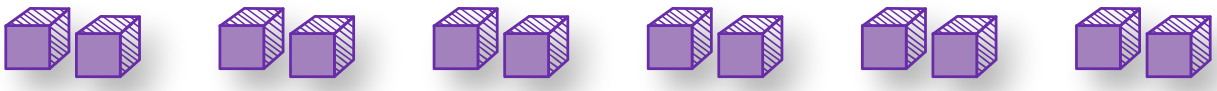 ____ 58 ____ 62 ____ ____

f) 76 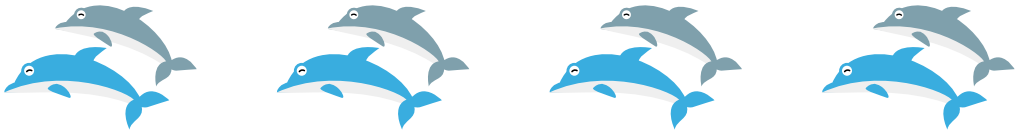 ____ ____ ____ ____

SUCCEEDU Worksheets

Easier

Answers

Complete the following sequences

a)

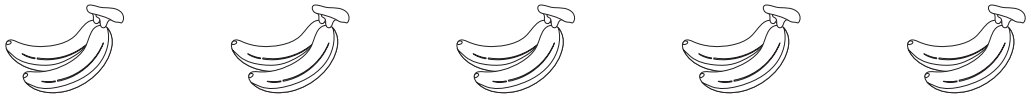

2 4 6 8 10 12

b)

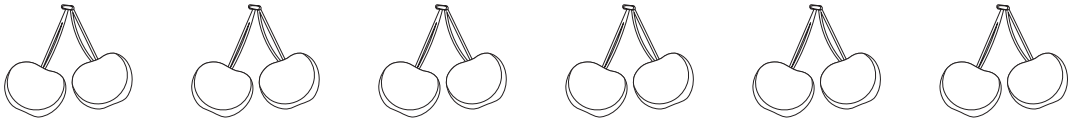

6 8 10 12 14 16 18

c)

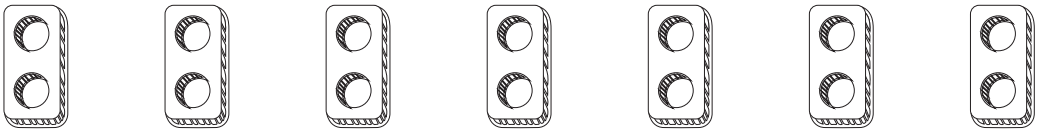

4 6 8 10 12 14 16 18

d)

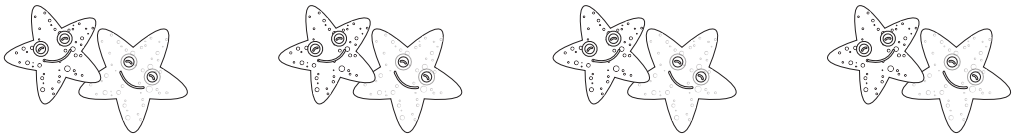

10 12 14 16 18

e)

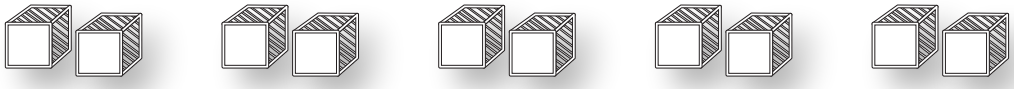

8 10 12 14 16 18

f)

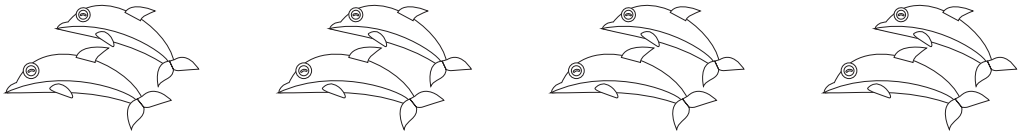

0 2 4 6 8

SUCCEEDU Worksheets

Medium

Answers

Complete the following sequences

a)

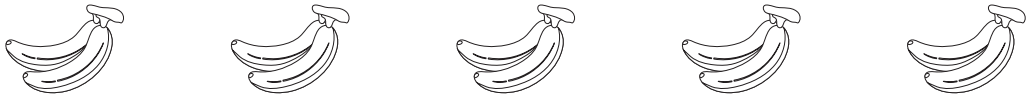

16 18 20 22 24 26

b)

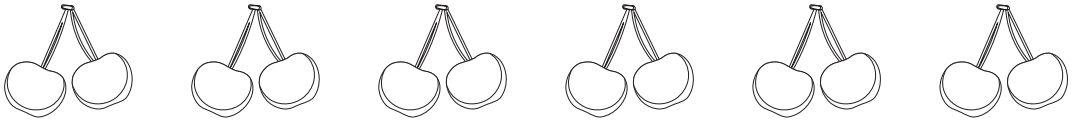

20 22 24 26 28 30 32

c)

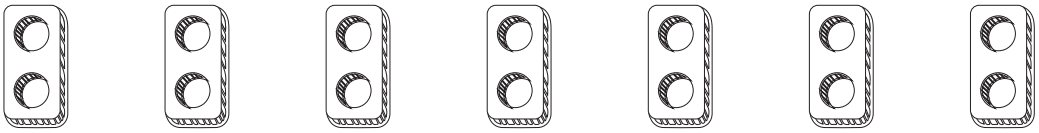

14 16 18 20 22 24 26 28

d)

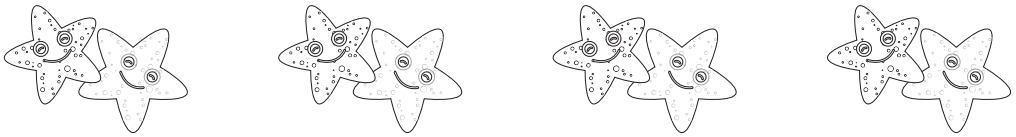

24 26 28 30 32

e)

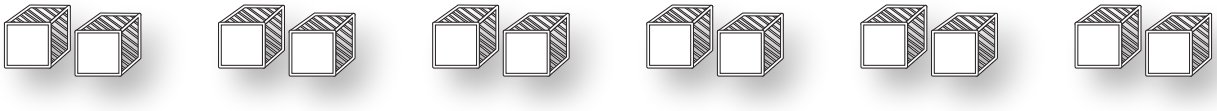

34 36 38 40 42 44

f)

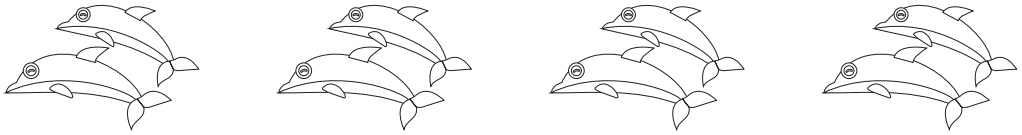

28 30 32 34 36

SUCCEEDU Worksheets

Challenge

Answers

Complete the following sequences

a)

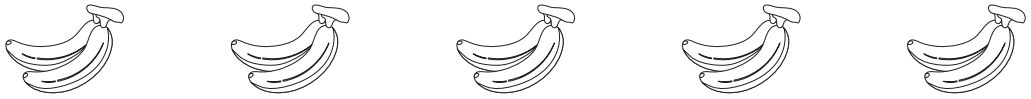

40 42 44 46 48 50

b)

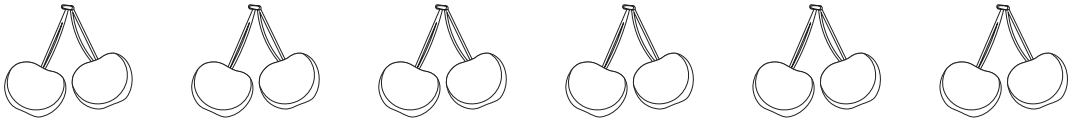

32 34 36 38 40 42 44

c)

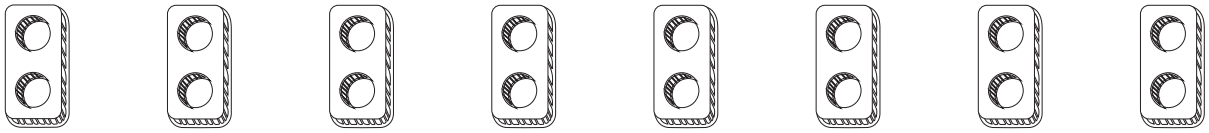

50 52 54 56 58 60 62 64

d)

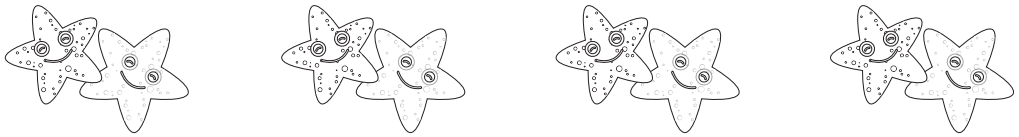

62 64 66 68 70

e)

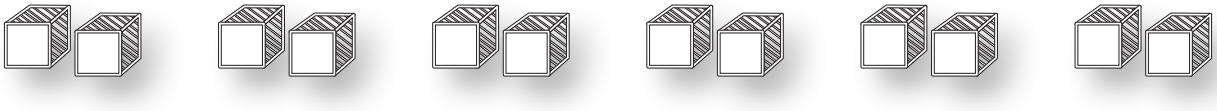

56 58 60 62 64 66

f)

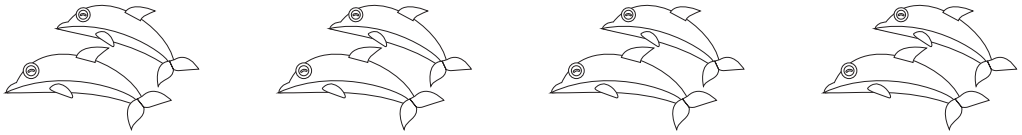

76 78 80 82 84

SUCCEEDU Worksheets