Mathematical Reasoning and Problem Solving

Year 1 Place Value: Counting objects and numbers up to 100

Use your understanding of place value to explain your thinking to the problems below

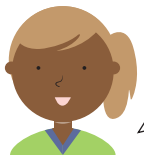

Mali

I have counted 4 cubes Am I correct?

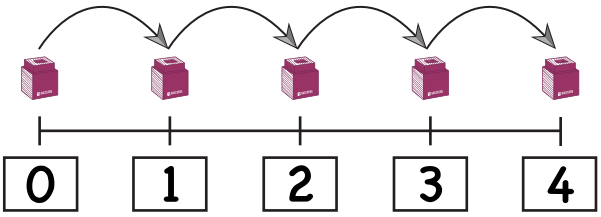

SUCCEEDU

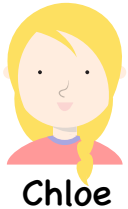

Chloe

Chloe is writing out the numbers 20 to 30. Can you spot her mistake?

20 , 12 , 22 , 23 , 24

SUCCEEDU

Circle the odd one out and explain why it is the odd one out.

42 43 44 54 46

SUCCEEDU

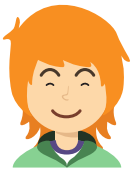

Jack

I am counting to 30. I will start counting from 22

What numbers will Jack say?

SUCCEEDU

Correct the following sequences

a) 25 , 26 , 28 , 29 , 30

b) 70 , 71 , 72 , 71 , 70

c) 84 , 83 , 82 , 81 , 79

SUCCEEDU

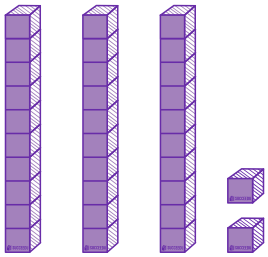

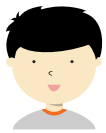

Can you explain what Kenzo has done wrong?

I have added the bricks 3 + 2 = 5

Kenzo

SUCCEEDU

SUCCEEDU Worksheets

Mathematical Reasoning and Problem Solving

Year 1 Place Value: Counting objects and numbers up to 100

Answers

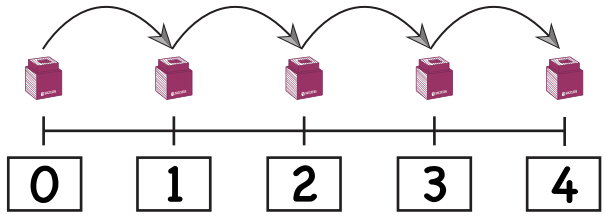

Mali is incorrect.
She has placed a cube on zero and not counted it.
There are 5 cubes not 4

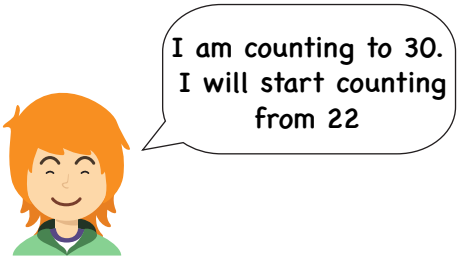

Chloe has written 12 instead of 21.
She has written the tens and ones the wrong way round

20 , 12 , 22 , 23 , 24

The odd one out is 54.
The numbers are going up by 1.
From 44 to 54, the number has gone up by 10

42 43 44 54 46

Jack

Jack will say
23, 24, 25, 26, 27, 28 and 29

Correct the following sequences

a) 25 , 26 , 27 , 28 , 29 , 30

b) 70 , 71 , 72 , 73 , 74

c) 84 , 83 , 82 , 81 , 80

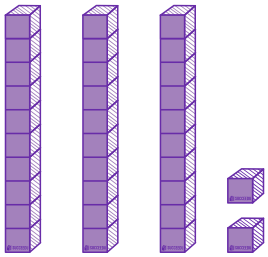

Can you explain what Kenzo has done wrong?

Kenzo has counted the sticks of 10 as 1's. There are 5 pieces but the sticks have a value of 10.
The actual amount is
10 + 10 + 10 + 2 = 32

SUCCEEDU Worksheets